The Decreasing-Time Algorithm

Lecture 35
Sections 8.4

Robb T. Koether

Hampden-Sydney College

Wed, Nov 15, 2017

1 The Decreasing-Time Algorithm

2 Assignment

Outline

1. The Decreasing-Time Algorithm
2. Assignment

The Decreasing-Time Algorithm

Definition (The Decreasing-Time Algorithm)

The decreasing-time algorithm creates a priority list in which the tasks arranged in order of decreasing time. It then proceeds as before.

Example (The Decreasing-Time Algorithm)

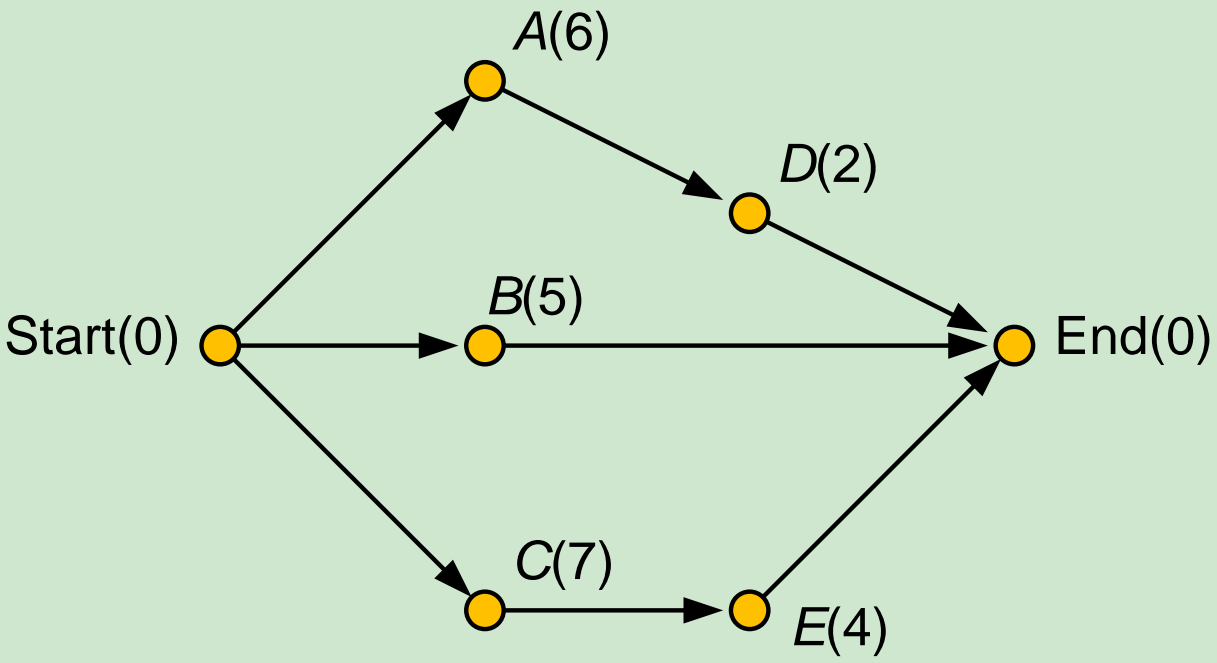

- Apply the decreasing-time algorithm with 2 processors.

Example (The Decreasing-Time Algorithm)

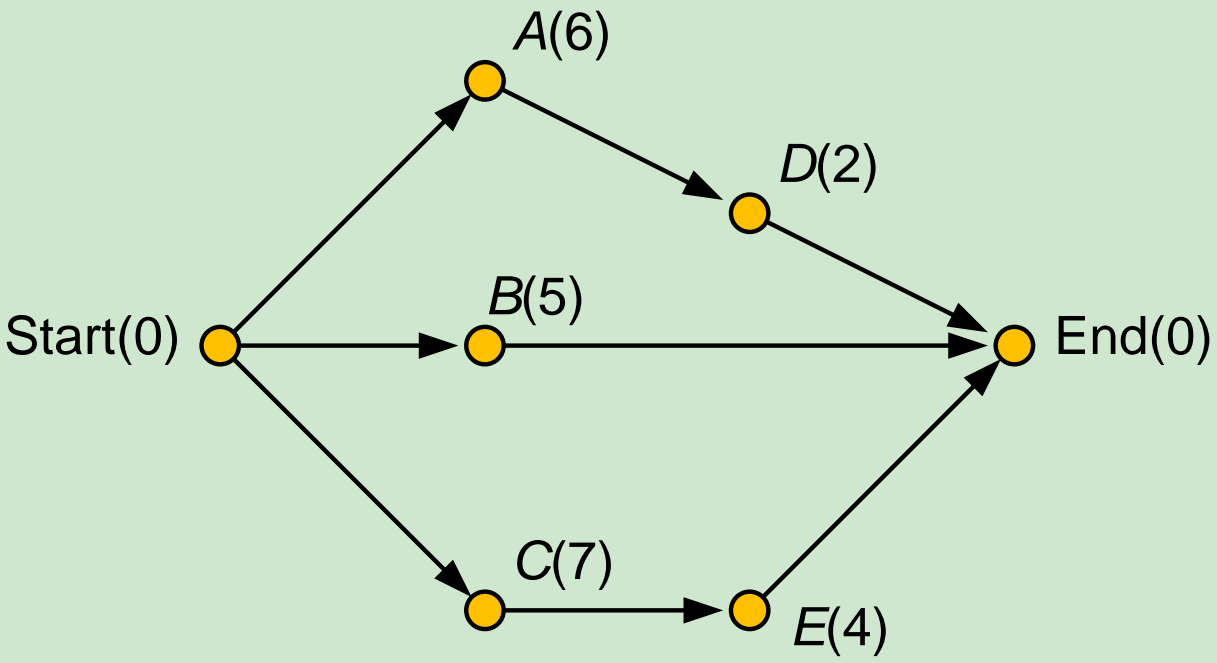

- Apply the decreasing-time algorithm with 2 processors.
- Apply it with 3 processors.

Example (The Decreasing-Time Algorithm)

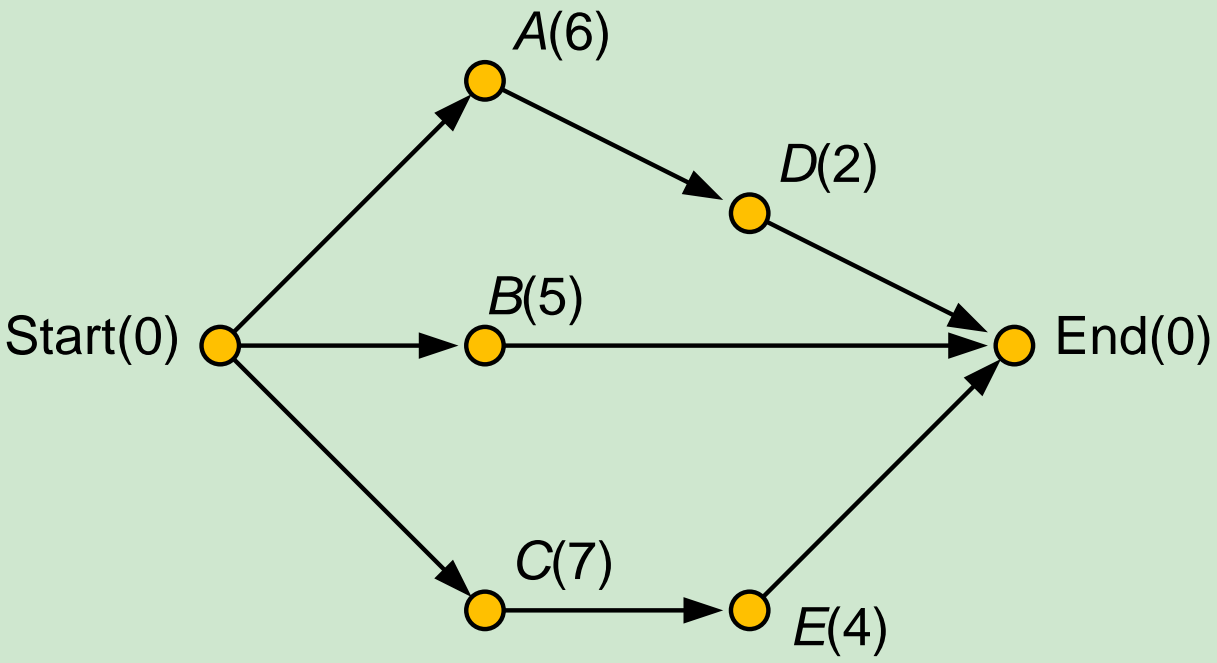

- Apply the decreasing-time algorithm with 2 processors.
- Apply it with 3 processors.
- Would it help to have 4 processors?

Example (The Decreasing-Time Algorithm)

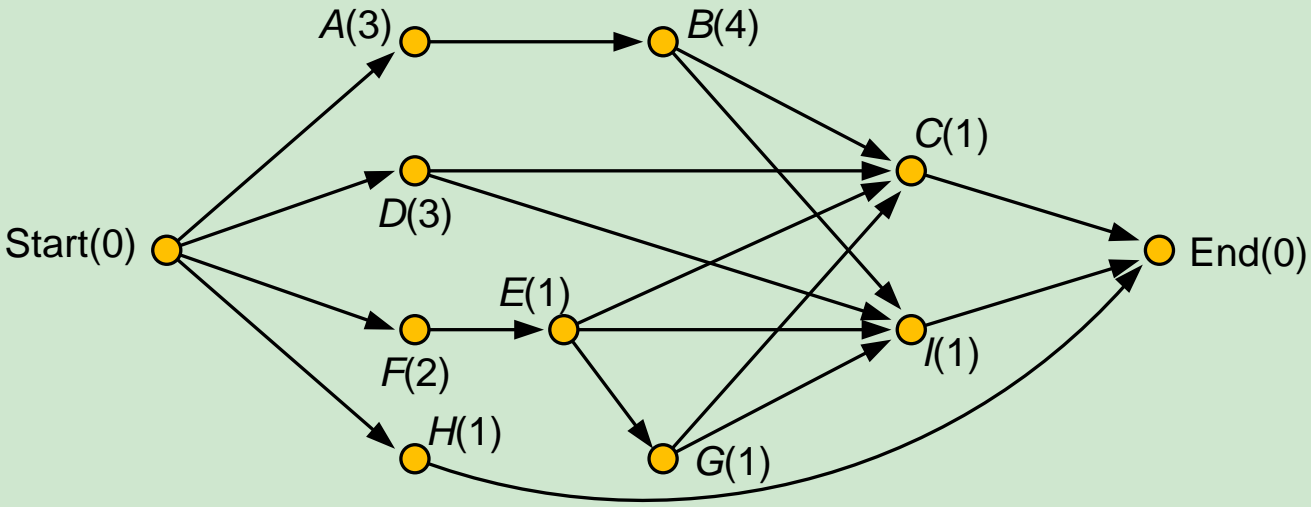

- Apply the decreasing-time algorithm with 2 processors.

Example (The Decreasing-Time Algorithm)

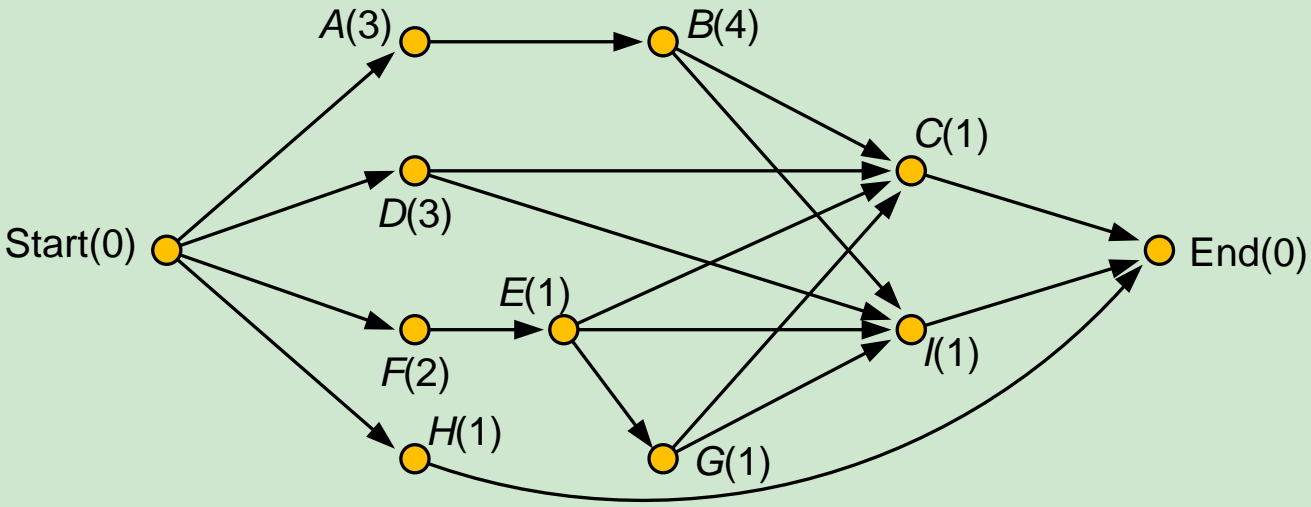

- Apply the decreasing-time algorithm with 2 processors.
- Apply it with 3 processors.

Example (The Decreasing-Time Algorithm)

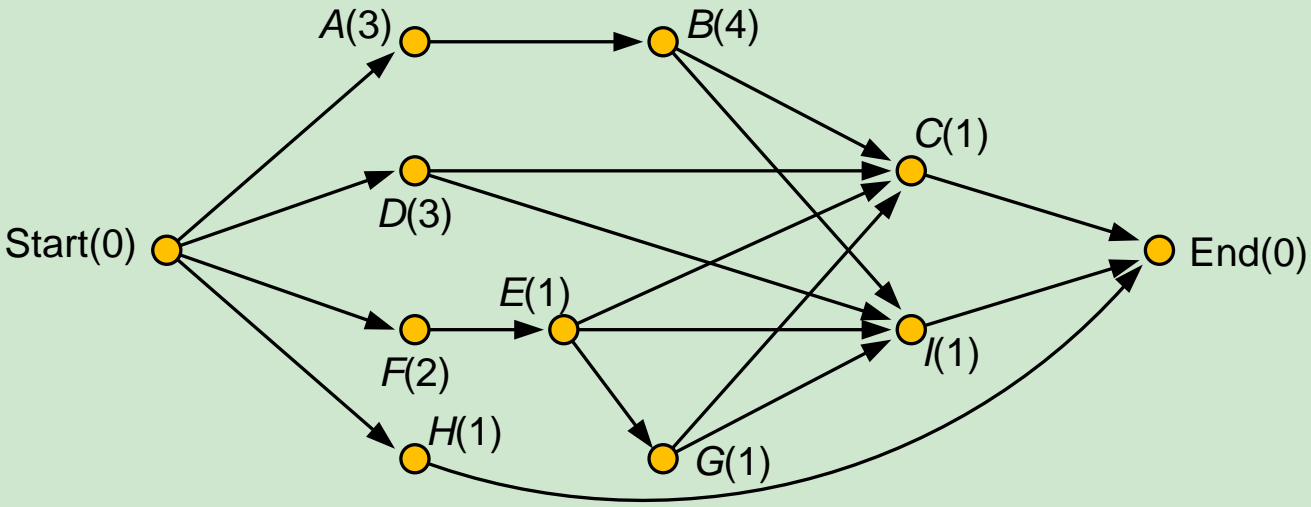

- Apply the decreasing-time algorithm with 2 processors.
- Apply it with 3 processors.
- Would it help to have 4 processors?

Task	Label	Prec. Tasks
Set up tables and chairs	$TC(1.5)$	
Set tablecloths and napkins	$TN(0.5)$	TC
Make flower arrangements	$FA(2.2)$	
Unpack crystal, china, etc.	$CC(1.2)$	
Put place settings on table	$PS(1.8)$	TN, CC
Arrange table decorations	$TD(0.7)$	FA, PS
Set up the sound system	$SS(1.4)$	
Set up the bar	$SB(0.8)$	TC

Outline

1. The Decreasing-Time Algorithm
2. Assignment

Assignment

Assignment

- Chapter 8: Exercises 41, 42, 43, 44, 47 (8th ed.).
- Chapter 8: Exercises 43, 44, 45, 46, 49 (98th ed.).